CHAPTER 4

Shapes

Level 1

Exercise 1

Name the following shapes.

1. 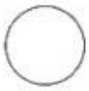 _____

2. 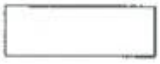 _____

3. 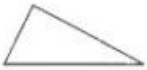 _____

4. 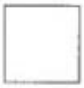 _____

5. 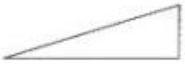 _____

6. 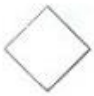 _____

7. 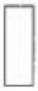 _____

8. 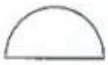 _____

9. 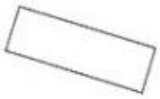 _____

10. 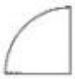 _____

Exercise 2

Name the shapes.

1. 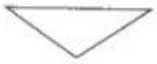 _____

2. 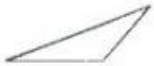 _____

3. 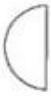 _____

4. 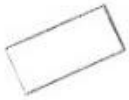 _____

5. 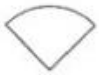 _____

6. 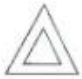 _____

7. 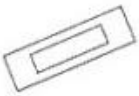 _____

8. 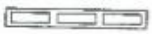 _____

9. 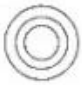 _____

10. 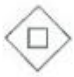 _____